EffortlessMath

Math Worksheets

Name: _____

Date: _____

Equations of Horizontal and Vertical Lines

Sketch the graph of each line.

1)

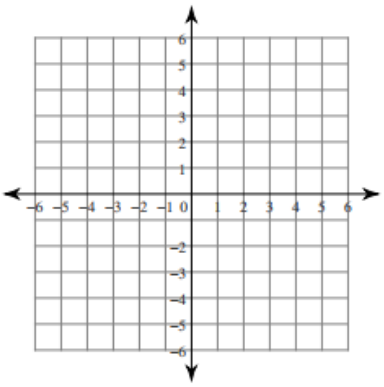

$y = 0$

2)

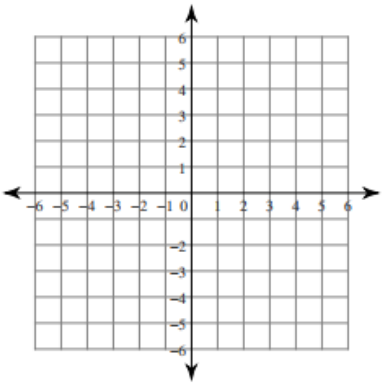

$y = 2$

3)

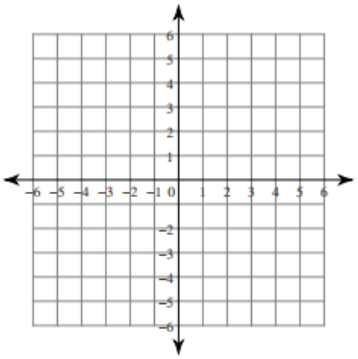

$x = -4$

4)

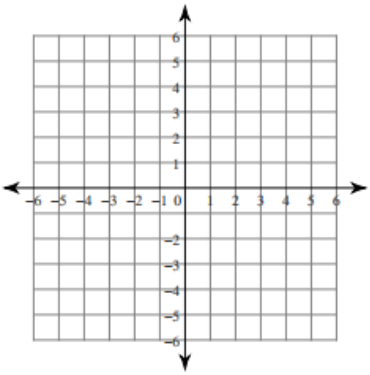

$x = 3$

5)

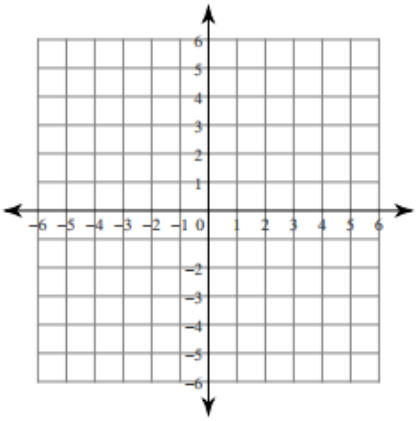

$y = -5$

6)

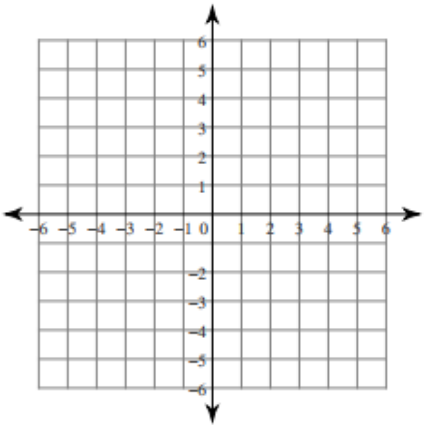

$x = 2$

Math Worksheets

Name: _____

Date: _____

Answers

Equations of horizontal and vertical lines

1)

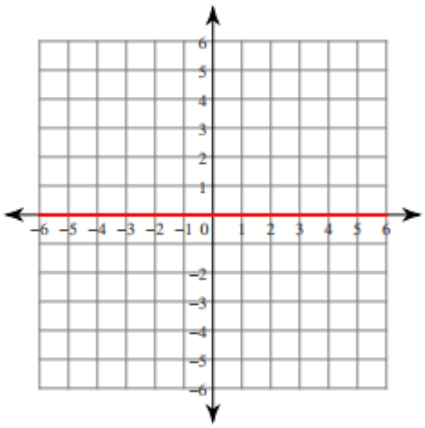

2)

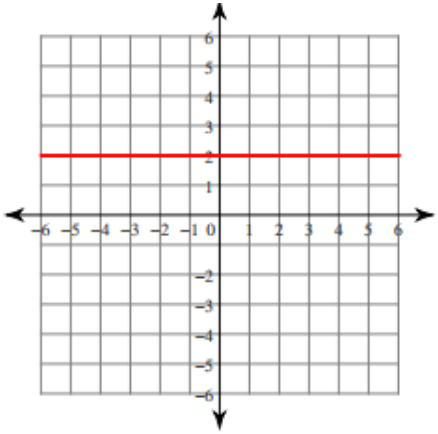

3)

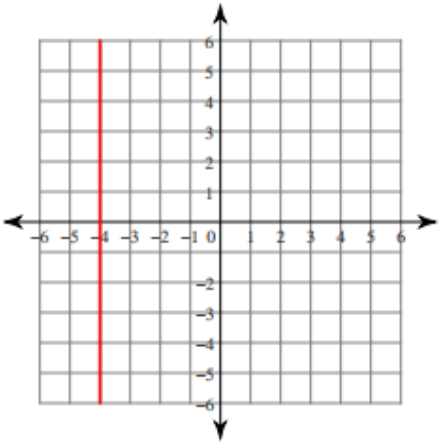

4)

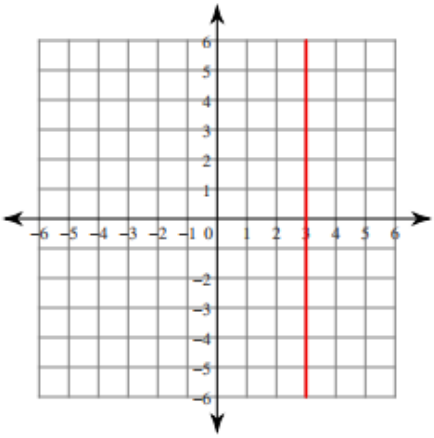

5)

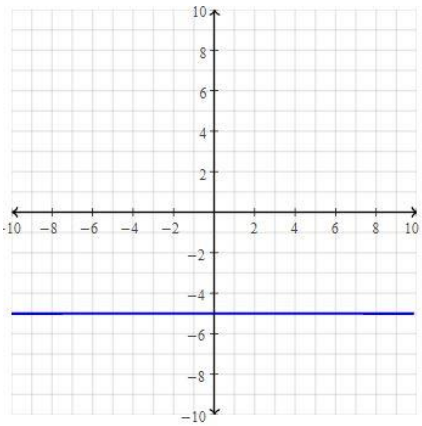

6)

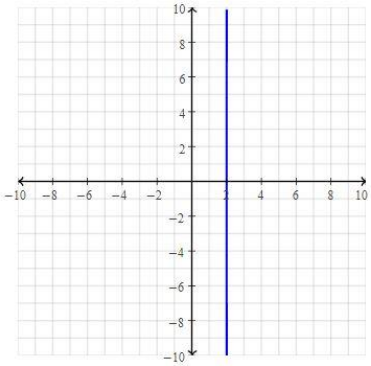