EffortlessMath

Math Worksheets

Name: _____

Date: _____

One–Step Inequalities

Solve each inequality and graph it.

1)

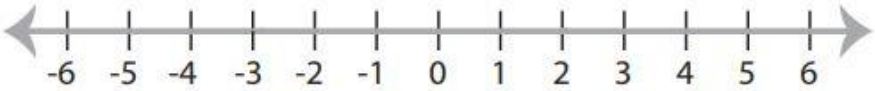

$x + 2 \geq 3$

2)

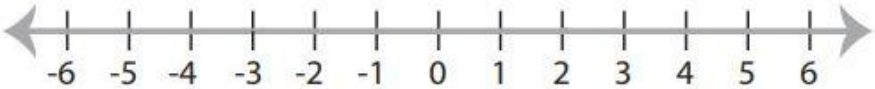

$x - 1 \leq 2$

3)

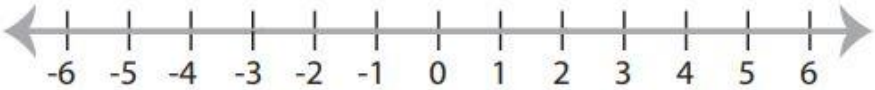

$2x \geq 12$

4)

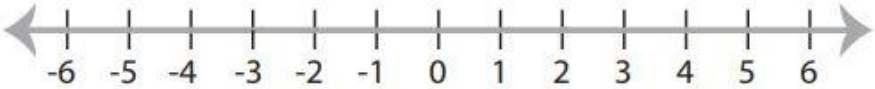

$4 + x \leq 5$

5)

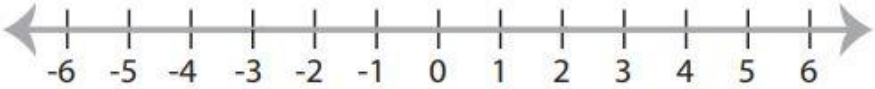

$x + 3 \leq -3$

6)

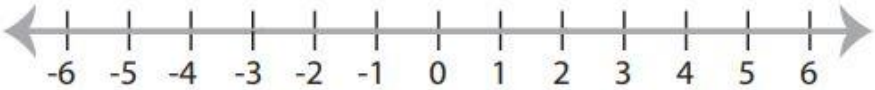

$4x \geq 16$

7)

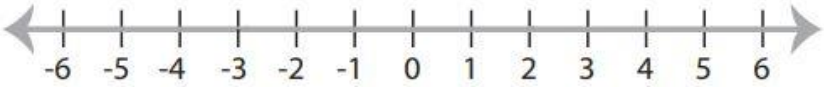

$9x \leq 18$

8)

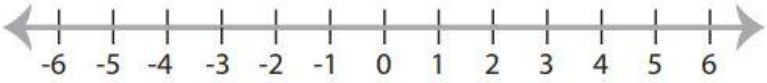

$x + 2 \geq 7$

bit.ly/3rrEIgL

Find more at

... So Much More Online! Please visit: EffortlessMath.com

Answers

One–Step Inequalities

1)

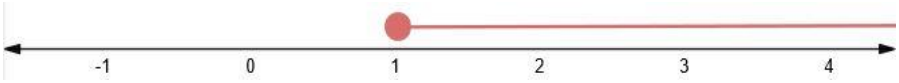

2)

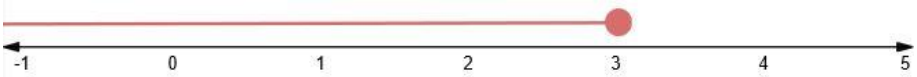

3)

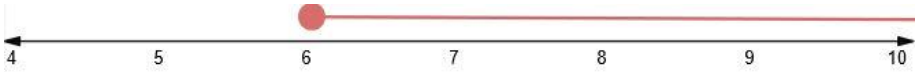

4)

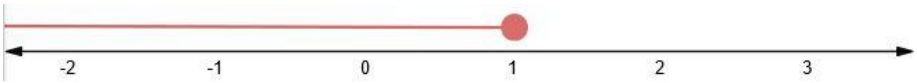

5)

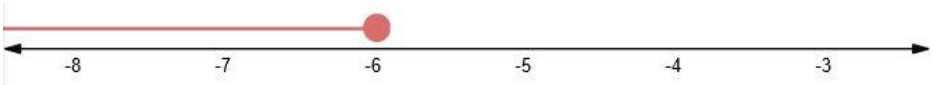

6)

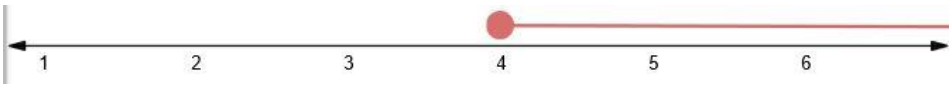

7)

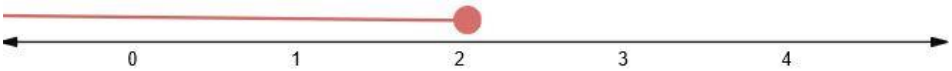

8)

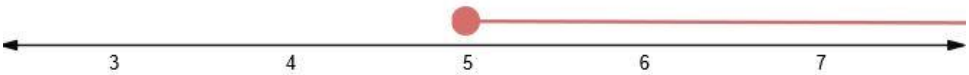